# Why Do We Have Day and Night?

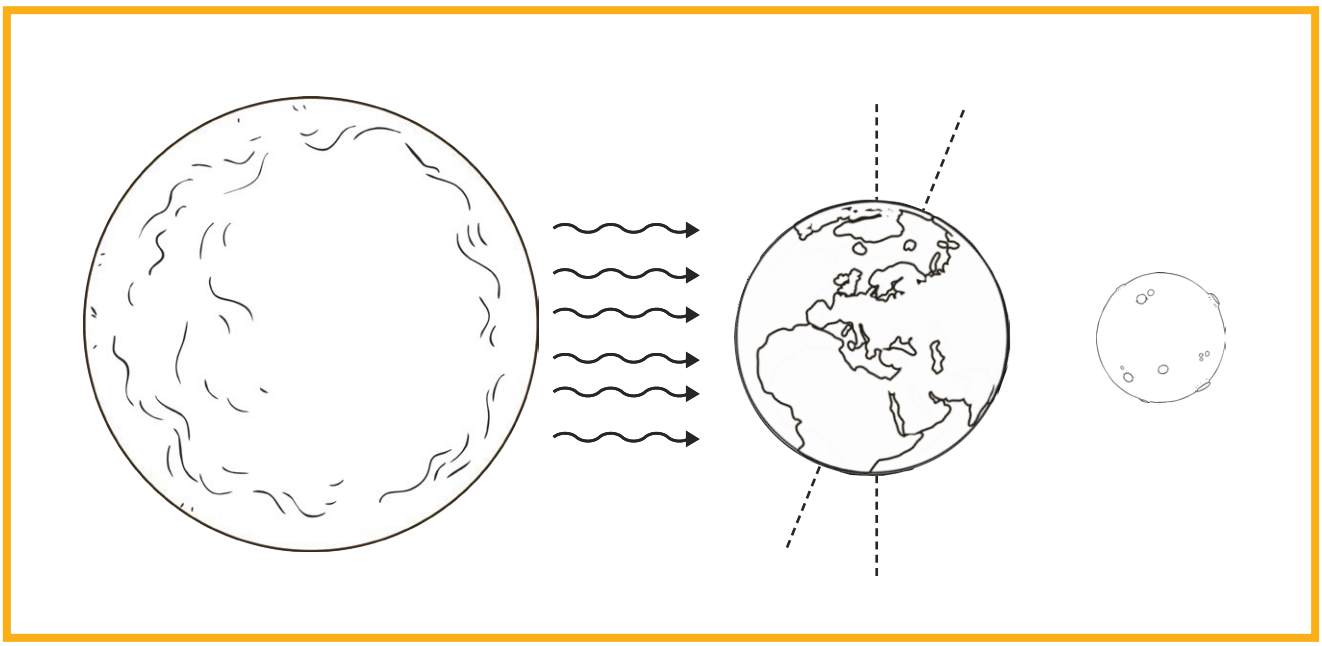

1. Label the **Earth**, **Sun** and **Moon** on the picture.
2. Can you explain why we have day and night by using the words in the box to complete each sentence?

   We live on the planet _____.

   Light comes from the _____.

   The Earth _____ on its axis once each day.

   When the Sun shines on Earth, we are in _____.

   When Earth spins away from the Sun we are in _____.

| | | | | |
|---|---|---|---|---|
| spins | night-time | daytime | Sun | Earth |

3. Colour in the picture to show which part of the Earth is in daytime and which part is in night-time.


twinkl Quality Standard Approved

# Why Do We Have Day and Night?

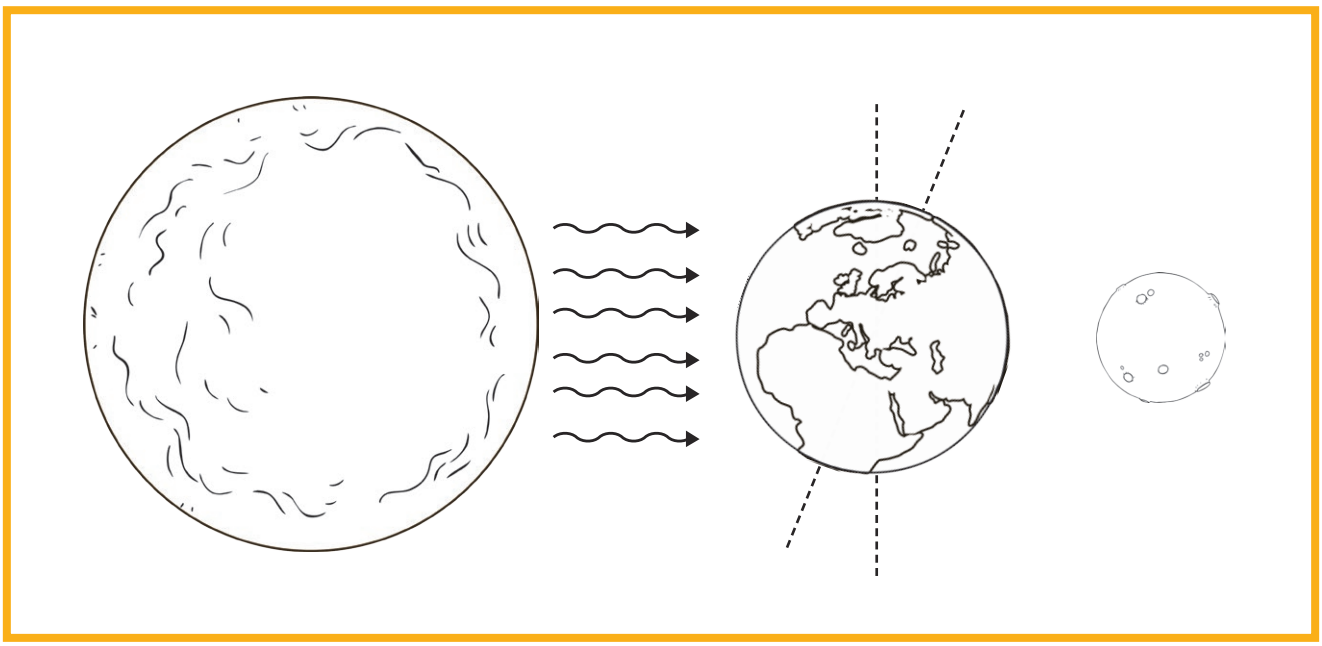

1. Label the **Earth**, **Sun** and **Moon** on the picture.
2. Can you explain why we have daytime and night-time? Use the word bank to help you!

_____

_____

_____

_____

_____

| Word Bank |
| --- |
| Earth Sun light daytime night-time spins Moon |

3. Colour in the picture to show which part of the Earth is in daytime and which part is in night-time.

# Why Do We Have Day and Night?

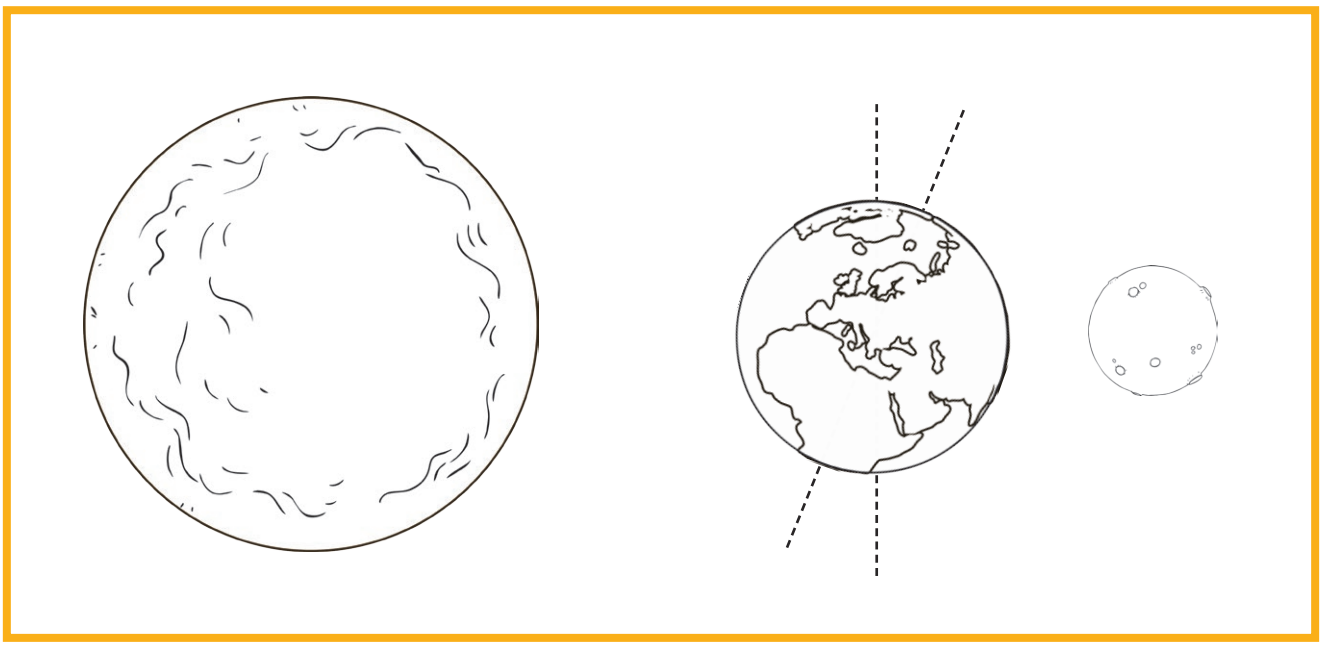

1. Label the **Earth**, **Sun** and **Moon** on the picture.

2. Can you explain why we have daytime and night-time?

_____

_____

_____

_____

_____

| Word Bank |
| --- |
| Earth Sun light daytime night-time spins axis Moon reflects |

3. Colour in the picture to show which part of the Earth is in daytime and which part is in night-time.