Name Date

NUMBER BONDS TO 10 SHEET 1

Draw the missing objects and complete the problem.

1)

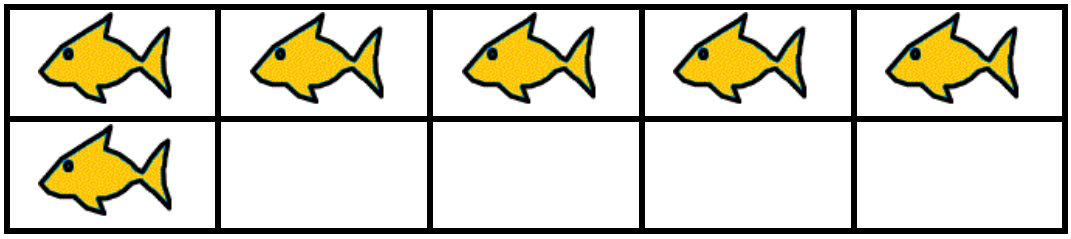

How many more to make 10? ____

2)

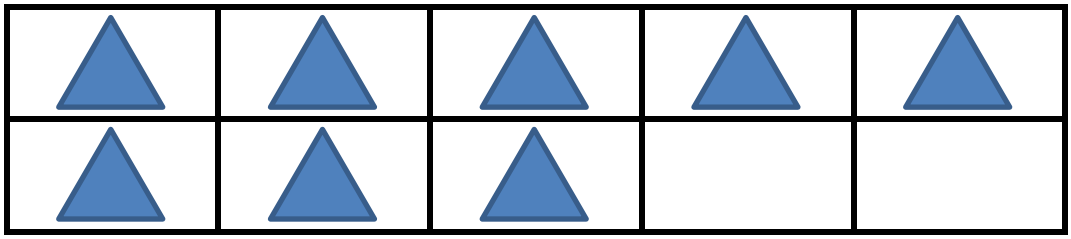

How many more to make 10? ____

3)

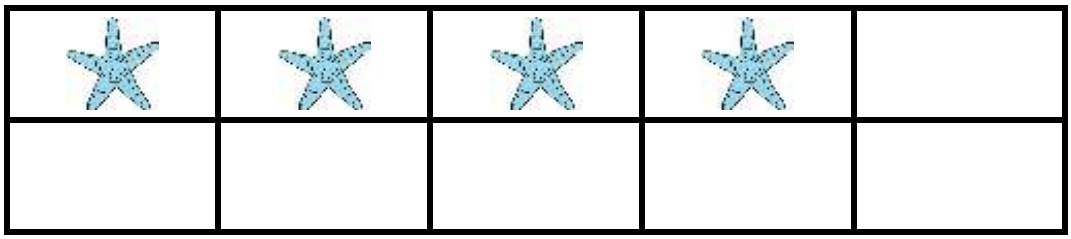

How many more to make 10? ____

4)

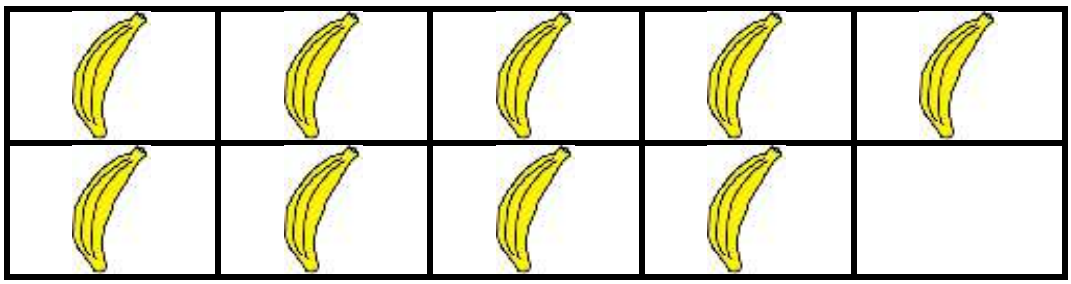

How many more to make 10? ____

Free Math Sheets, Math Games and Math Help
MATH-SALAMANDERS.COM

Name Date

NUMBER BONDS TO 10 SHEET 1 ANSWERS

Draw the missing objects and complete the problem.

1)

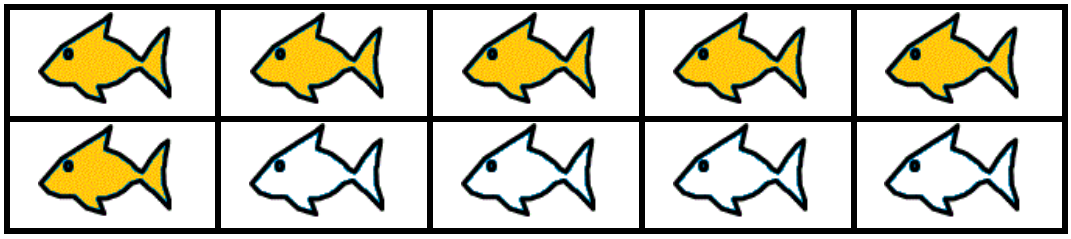

How many more to make 10? 4

2)

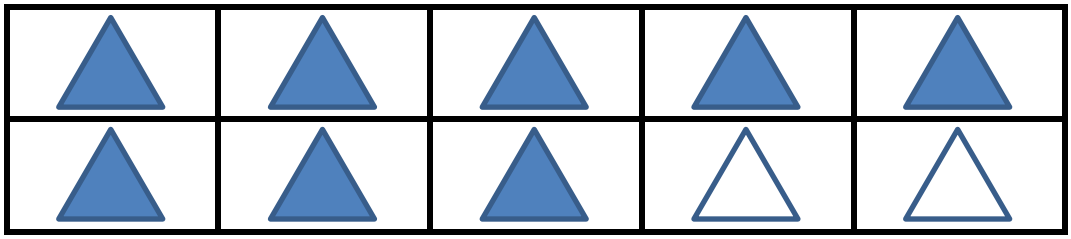

How many more to make 10? 2

3)

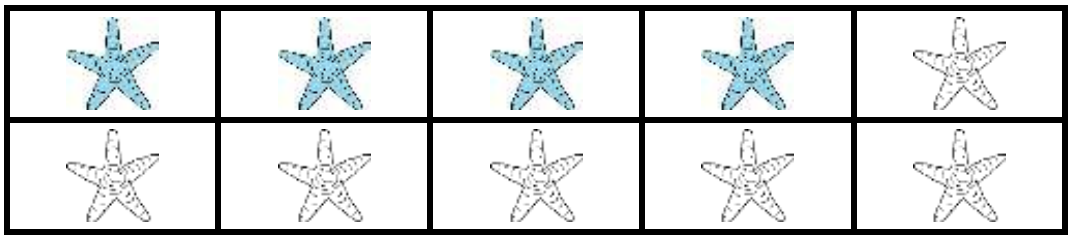

How many more to make 10? 6

4)

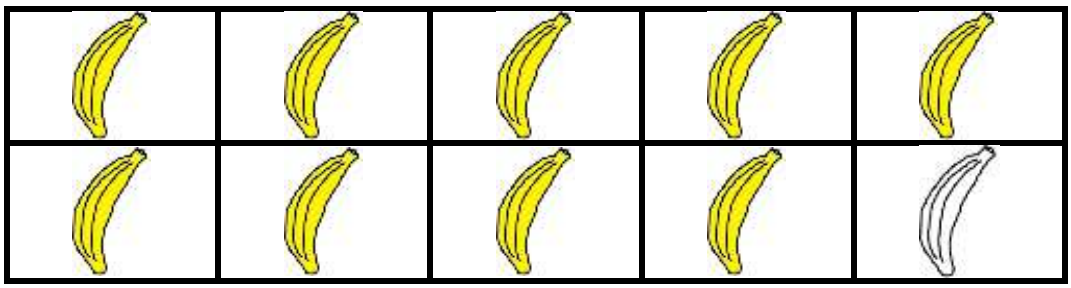

How many more to make 10? 1

Free Math Sheets, Math Games and Math Help
MATH-SALAMANDERS.COM